DO YOUR TUESDAY WARM UP

Defined Terms

- Now that we know what undefined terms are, what are defined terms?
- What is classified as a defined term?
- Defined terms are terms that are defined by undefined terms.

Line Segment

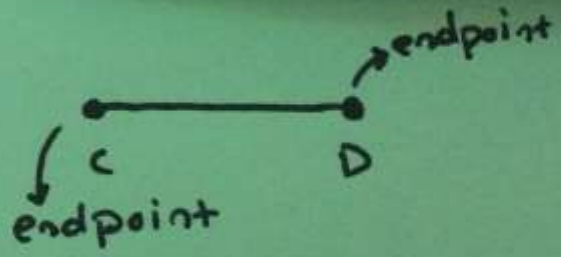

plane

a portion of a line with two endpoints

$\overline{CD}$

$\overline{DC}$

ray

Ray

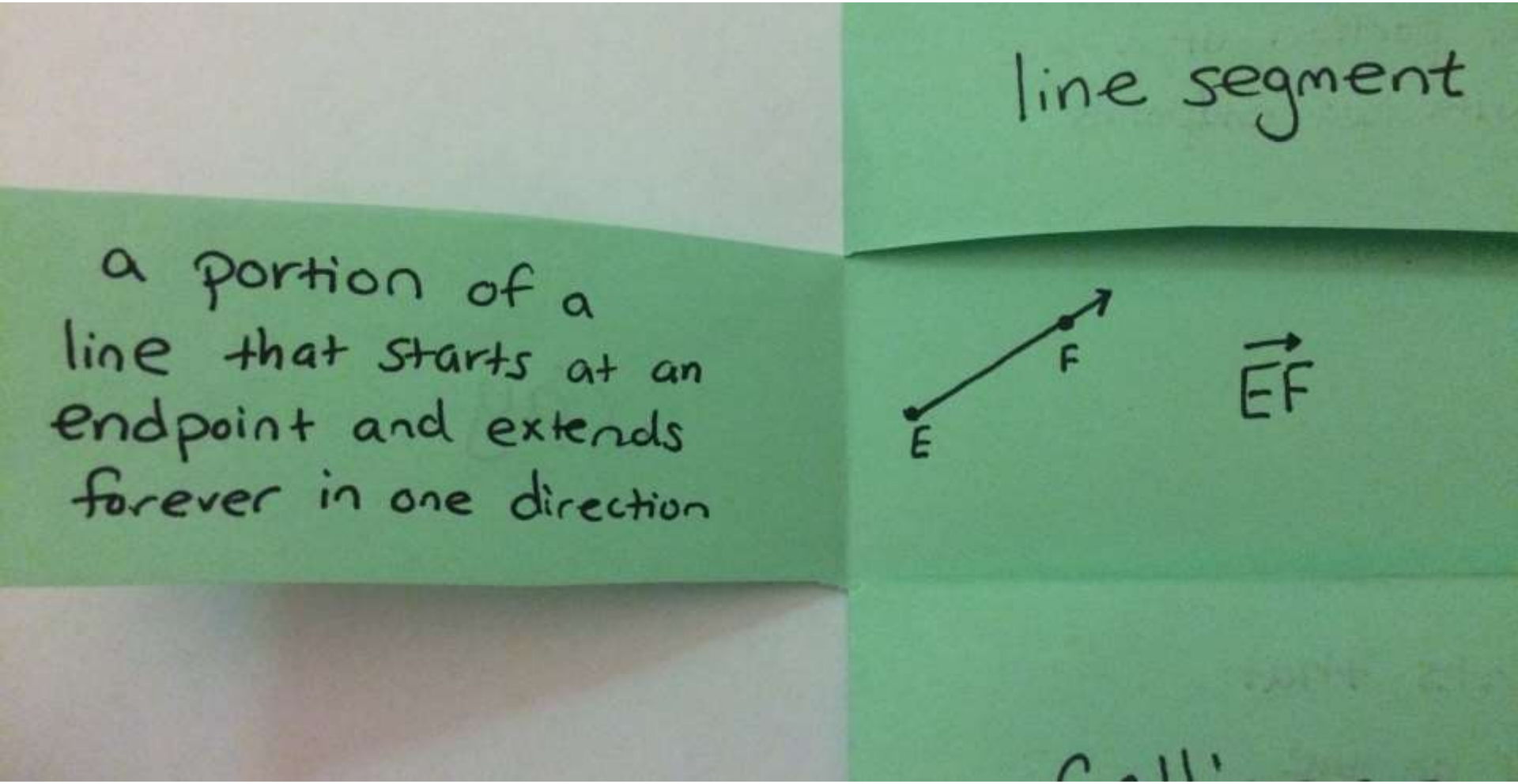
line segment
a portion of a line that starts at an endpoint and extends forever in one direction
F
E
$\overrightarrow{EF}$

Quick Reflection

- Is $\overrightarrow{KJ}$ the same as $\overrightarrow{JK}$?

Collinear

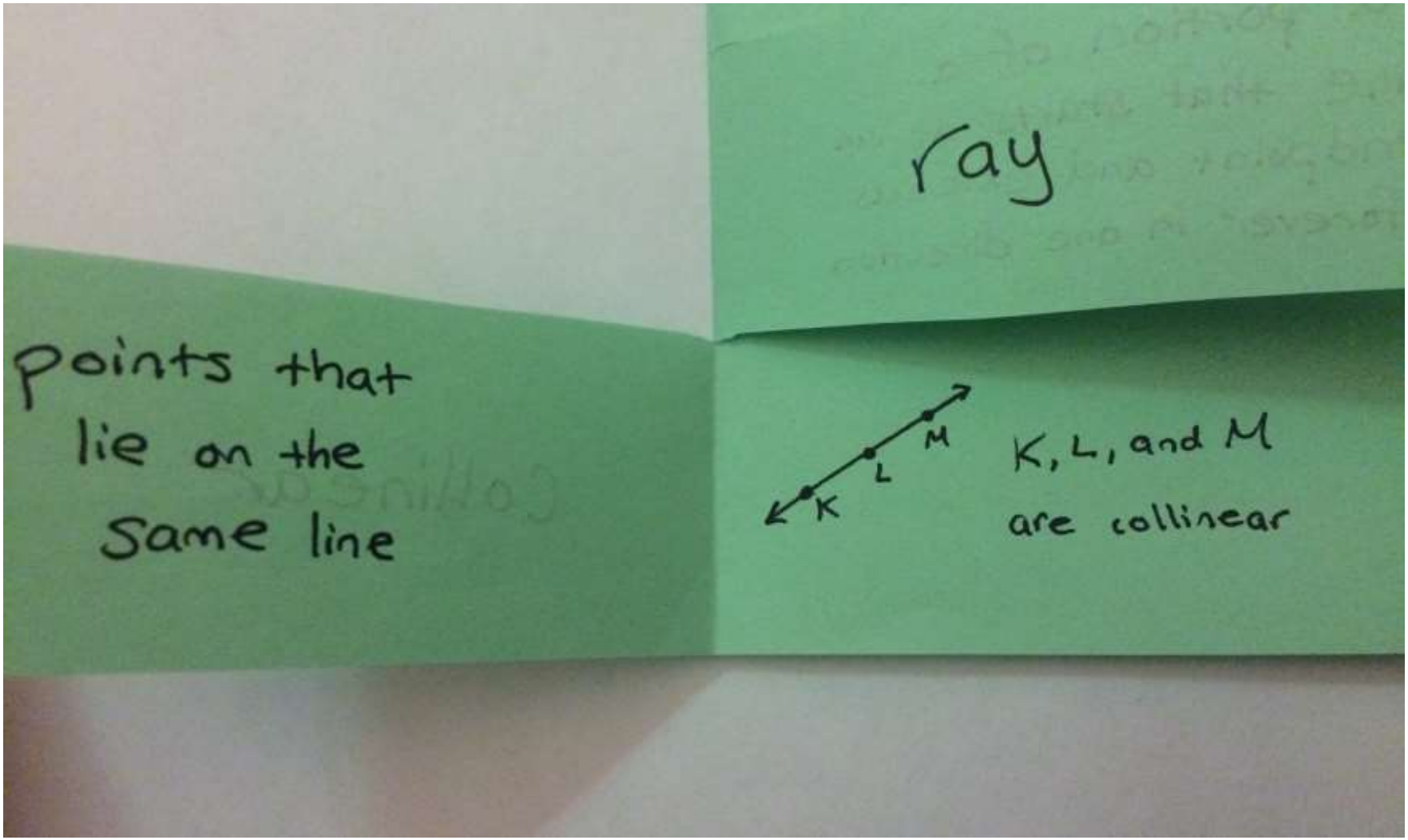
ray
points that lie on the same line
K
L
M
K, L, and M are collinear

Coplanar

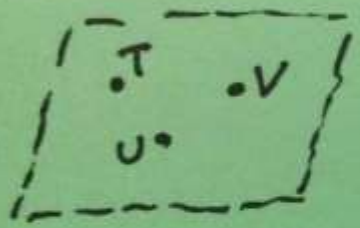

T, U, and V are coplanar

points that lie on the same plane

midpoint

BACK OF FOLDABLE

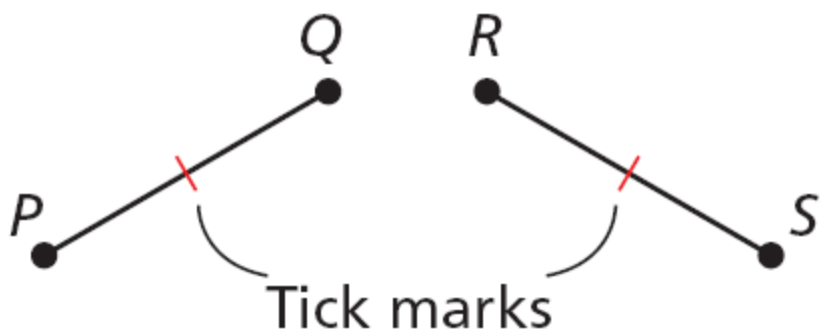

Congruent segments are segments that have the same length. In the diagram, *PQ* = *RS*. ***Tick marks*** are used in a figure to show segments of equal length.

Midpoint

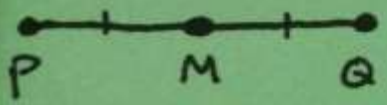

Coplanar

point M is the midpoint of $\overline{PQ}$

$PM = MQ$

"the length of PM"

point that divides a segment into two segments of equal length

Segment bisector

Segment Bisector

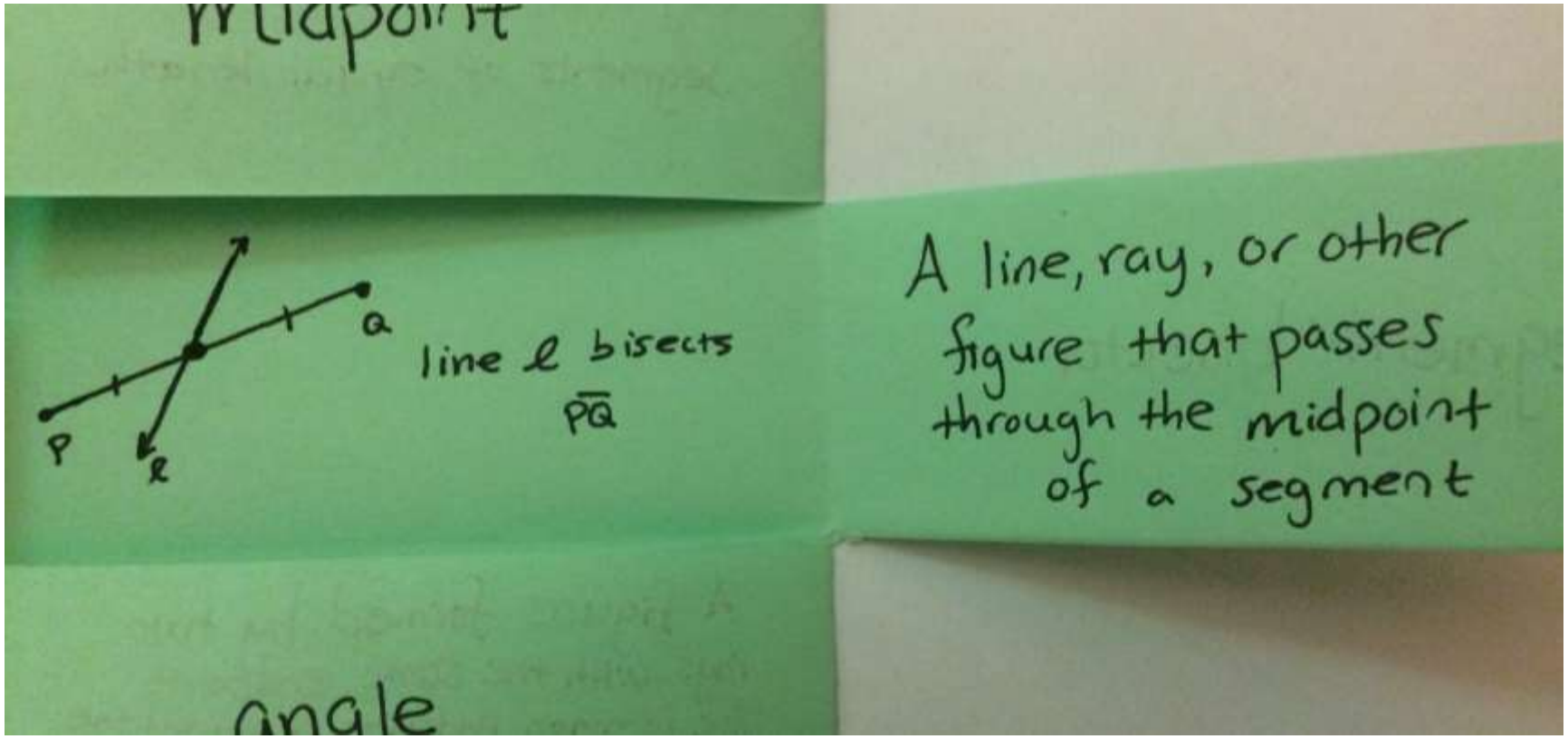

WHAT IS AN ANGLE?

Naming Angles

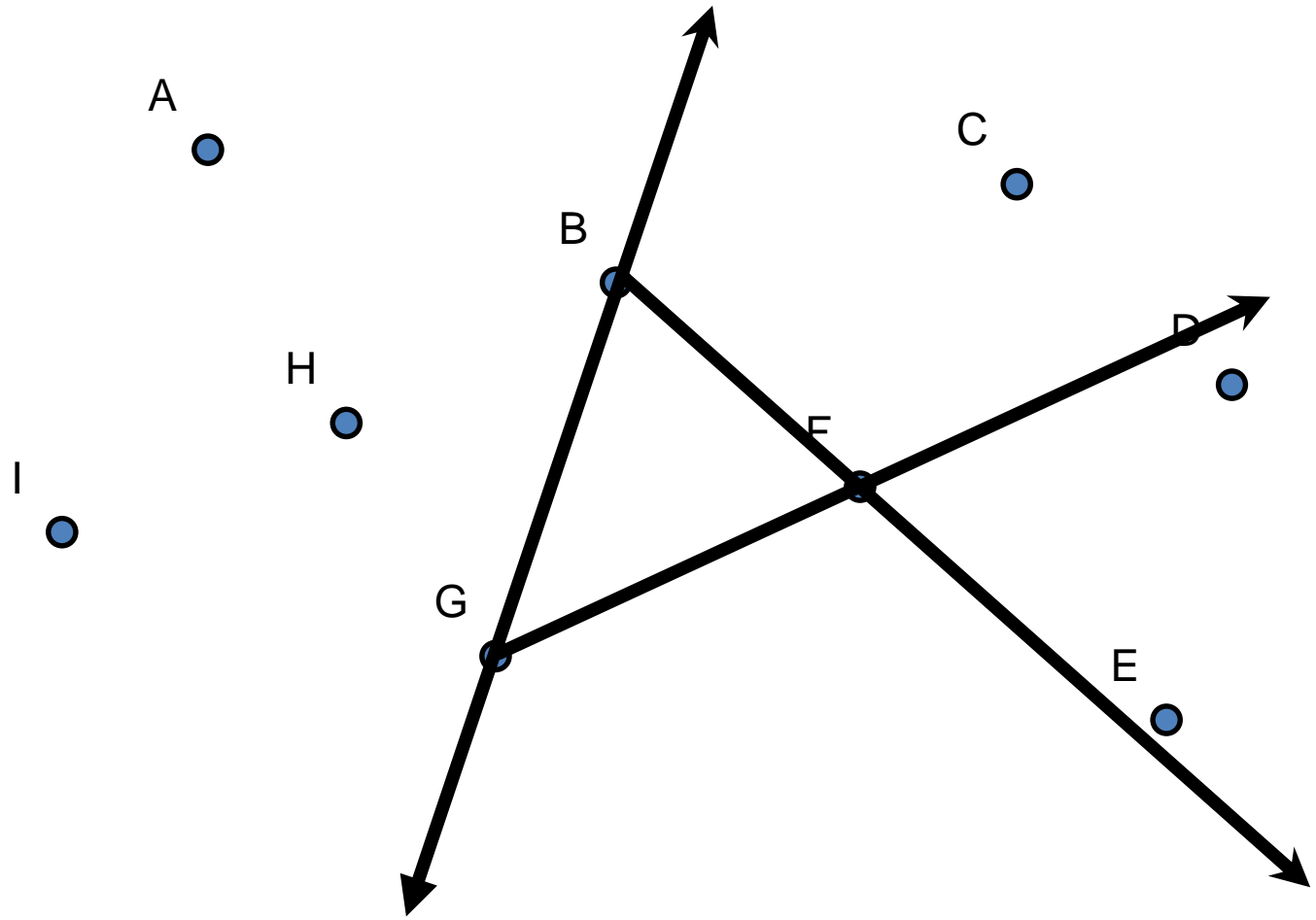

Angle

Segment bisector

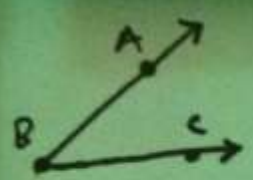

∠ABC
∠CBA
∠B

} vertex must be in the middle when you name angles!

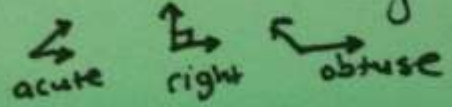

A figure formed by two rays with the same endpoint. The common endpoint is called the vertex of the angle.

The rays are the sides of the angle

angle bisector

pg. 791

Types of Angles

Acute Angle	Right Angle	Obtuse Angle	Straight Angle
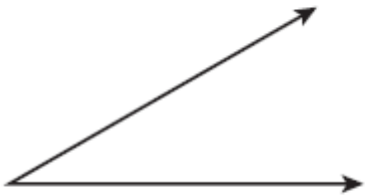	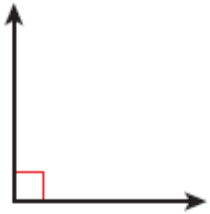	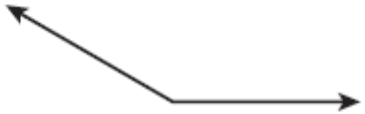	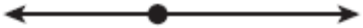
Measures greater than 0° and less than 90°	Measures 90°	Measures greater than 90° and less than 180°	Formed by two opposite rays and meaures 180°

pg. 790

Give Four Ways to Name this Angle

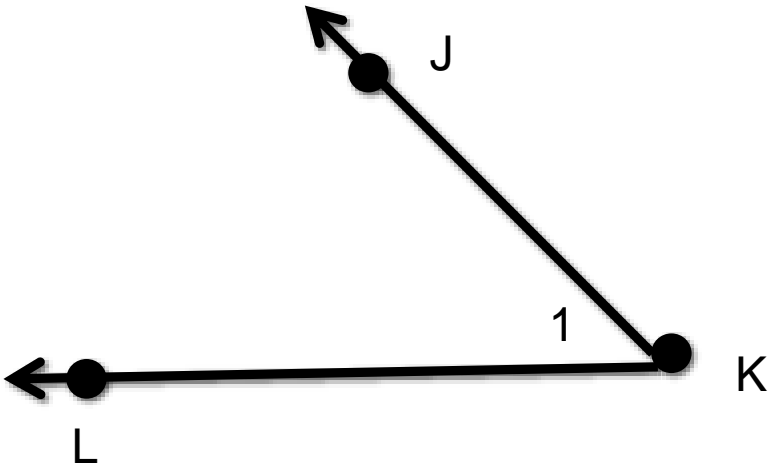

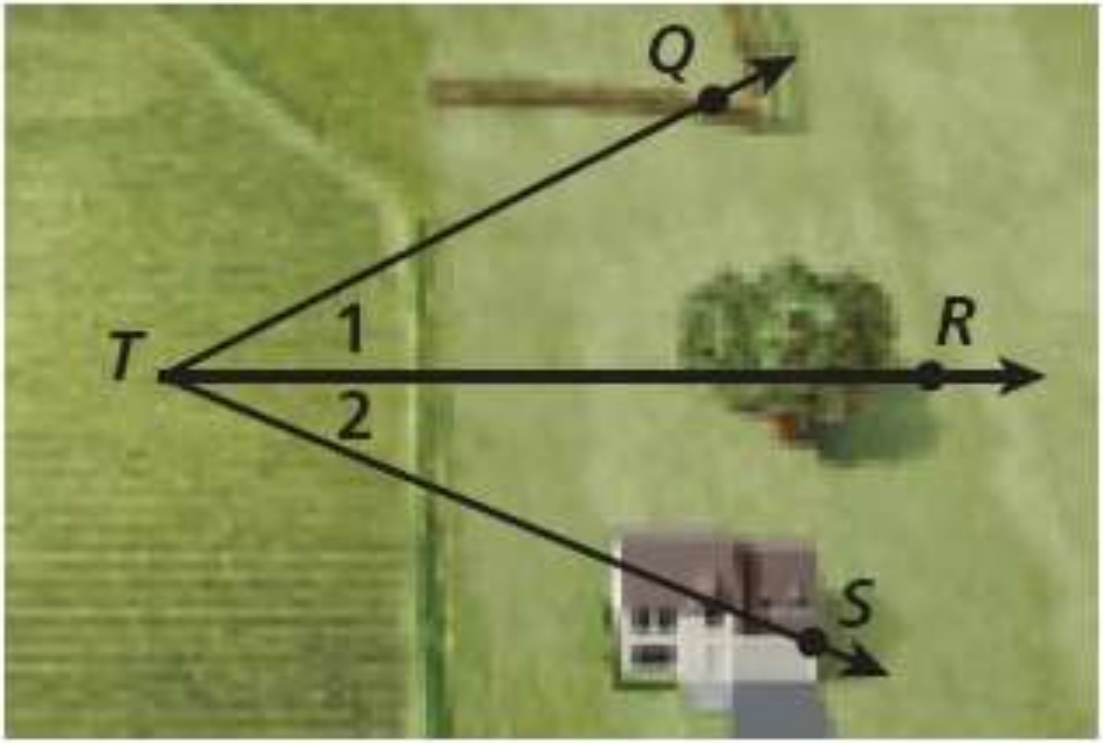

Write the different ways you can name the angles in the diagram.

$\angle RTQ$, $\angle STR$, $\angle 1$, $\angle 2$

On back of foldable!

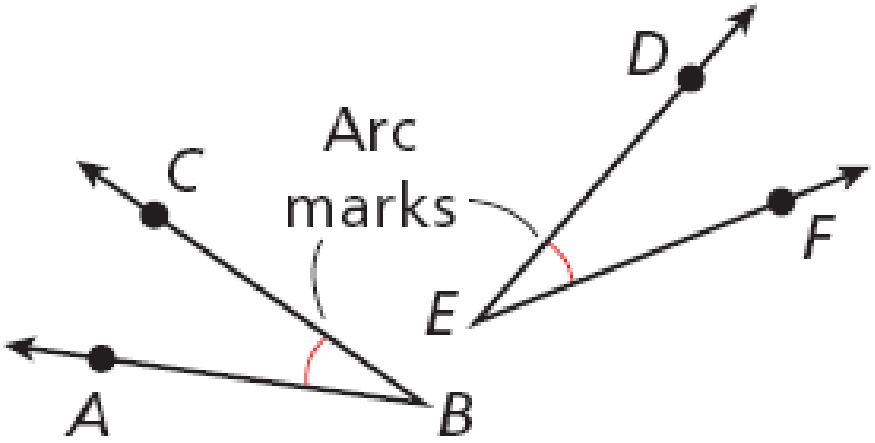

<u>Congruent angles</u> are angles that have the same measure. In the diagram, m$\angle ABC$ = m$\angle DEF$. *Arc marks* are used to show that the two angles have equal measures.

A Distinction!

$\angle ABC$ refers to the angle

$m\angle ABC$ refers to the measurement of the angle

Angle Bisector

angle

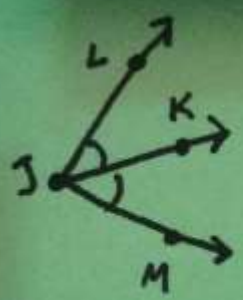

$\overrightarrow{JK}$ bisects $\angle LJM$

$m\angle LJK = m\angle KJM$

↳ "the measure of angle LJK"

A ray that divides an angle into two congruent angles.

Postulate

Measuring Angles

pg. 791

- The **measure** of an angle is usually given in degrees. Since there are 360° in a circle, one **degree** is 1/360 of a circle.

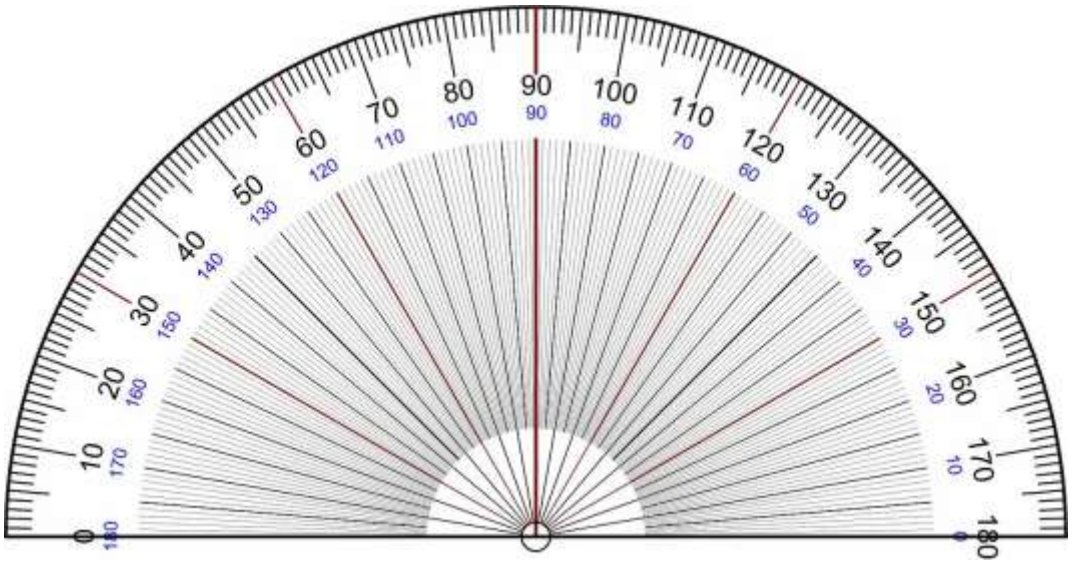

- We can use **protractors** to measure angles.

Let’s play with protractors!

Construct a 50 degree angle.
Construct a 35 degree angle that faces up like a v.
Construct a 120 degree angle.

Postulate

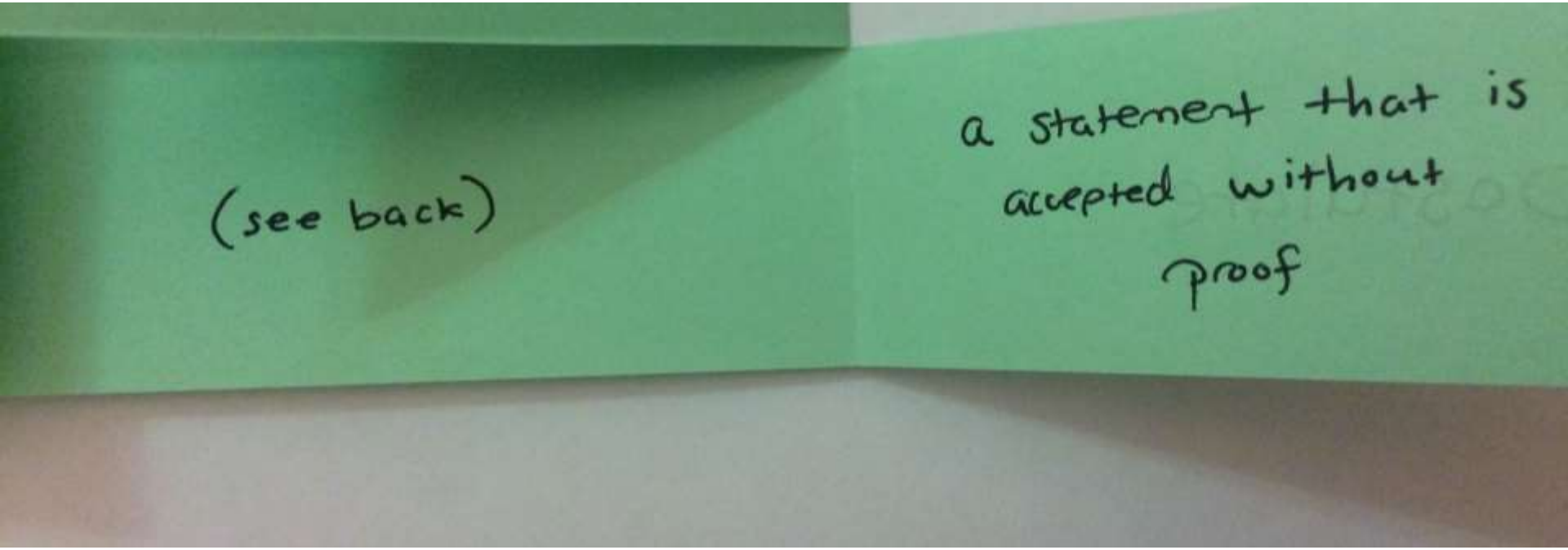